Forming Number Bonds

Write the correct numbers on the lines and in the boxes.

1. 5 → 2, ☐ ____ + ____ = 5

2. 5, 5 → ☐ 5 + ____ = ____

3. 9 → 3, ☐ ____ + ____ = 9

4. 2, ☐ → 7 ____ + 5 = ____

Conquer Pre-school Mathematics K2A
© Singapore Asia Publishers Pte Ltd. All rights reserved.
Reproducible for home/classroom use only.
STRICTLY NOT FOR SALE.

Activity_Con.PreSch Math K2A.indd 5 9/2/2015 2:07:47 PM

Write the correct numbers on the lines and in the boxes.

5

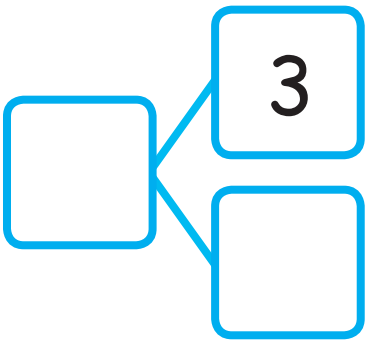

____ + 3 = 19

6

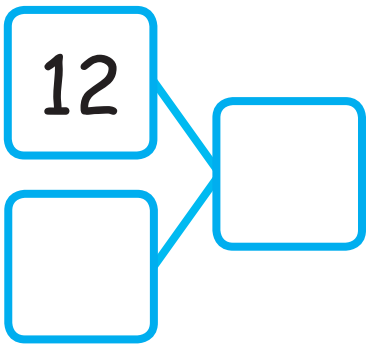

12 + ____ = 15

7

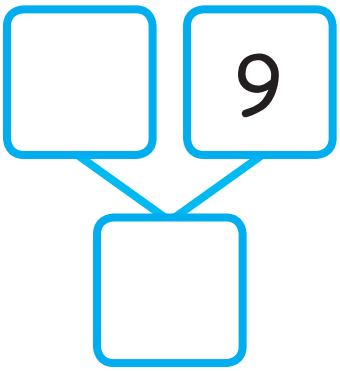

9 + ____ = 18

8

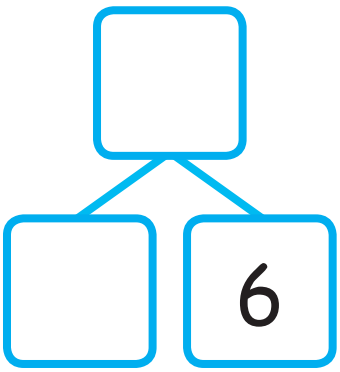

____ + 6 = 16

Conquer Pre-school Mathematics K2
© Singapore Asia Publishers Pte Ltd. All rights reserved.
Reproducible for home/classroom use only.
STRICTLY NOT FOR SALE.

Activity_Con.PreSch Math K2A.indd 6 9/2/2015 2:07:47 PM